Worksheet 4

How many containers needed to fill the big container? colour them in blue.

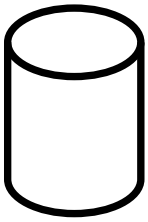 1 litre	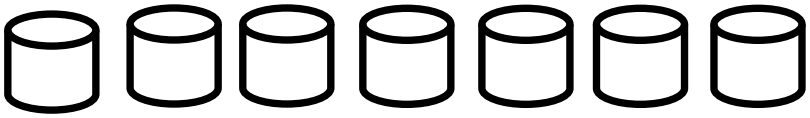 200 ml Each
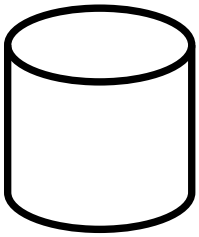 2 litres	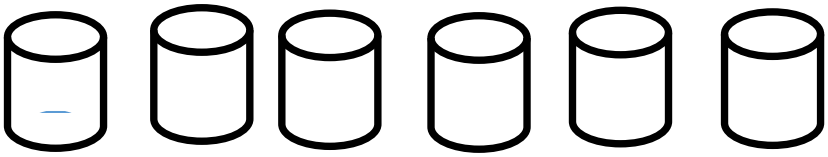 500 ml each
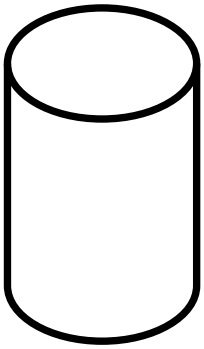 5 litres	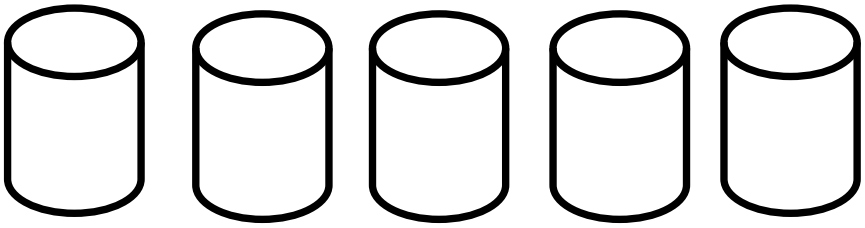
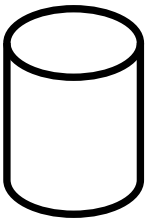 1 litres	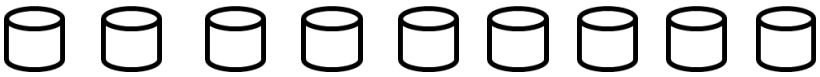 100ml each